How many ways to choose?

	Choose 0	choose 1	2	3	4	5
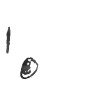	1	1				
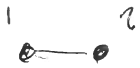	1	2	1			
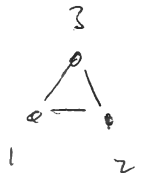	1	3	3	1		
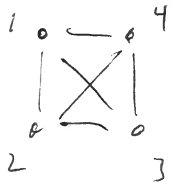	1	4	6	4	1	
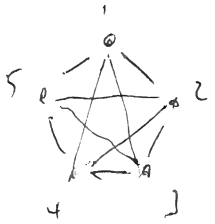	1	5	10	10	5	1

How many ways can I choose 2?

How many ways can I leave 2 out?

So this is how it en....